# 3 MULTIPLICATION AND DIVISION (I)

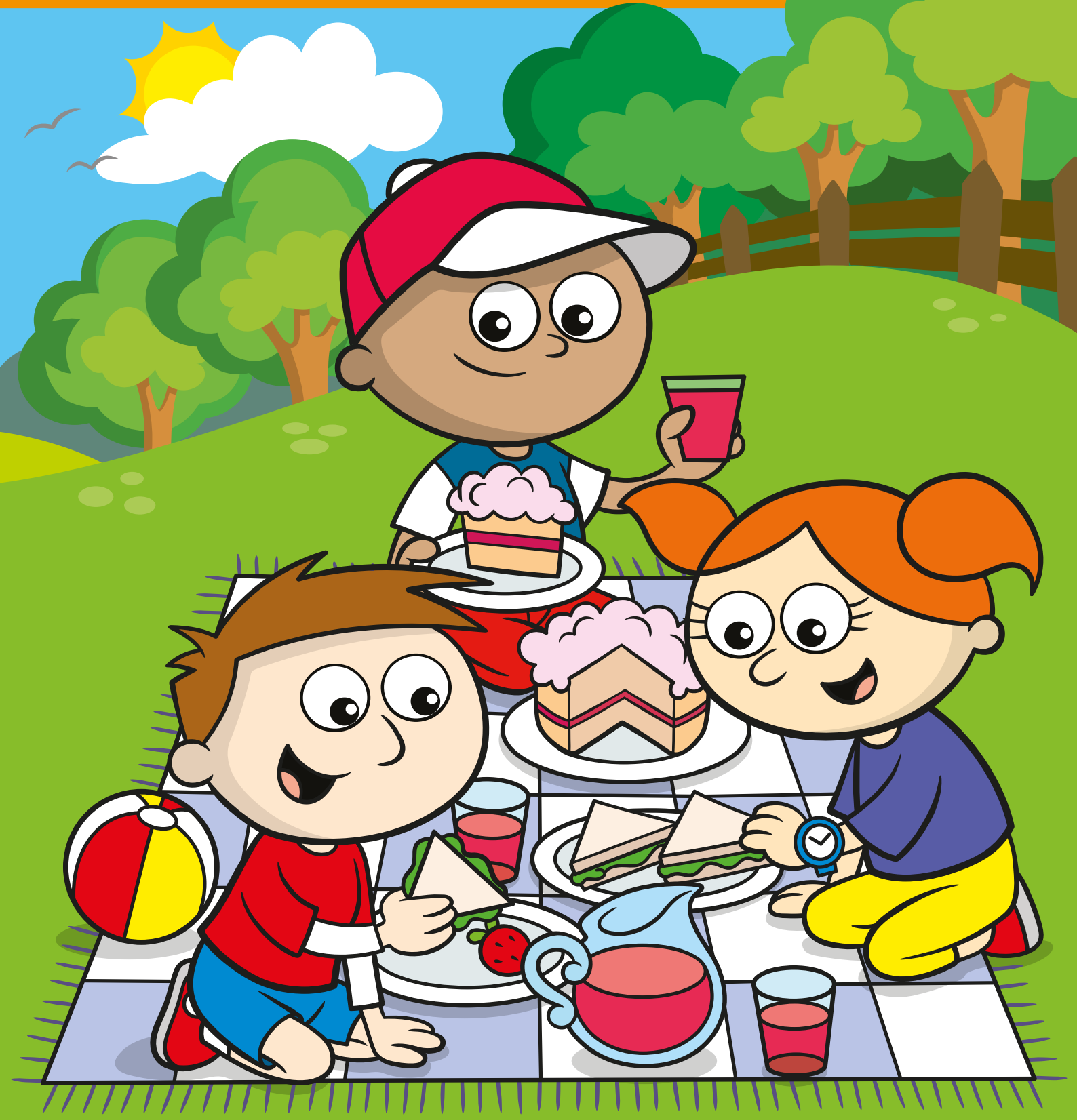

From White Rose Maths schemes for Year 3 Autumn Term

**BLOCK 3 - MULTIPLICATION AND DIVISION (I)**

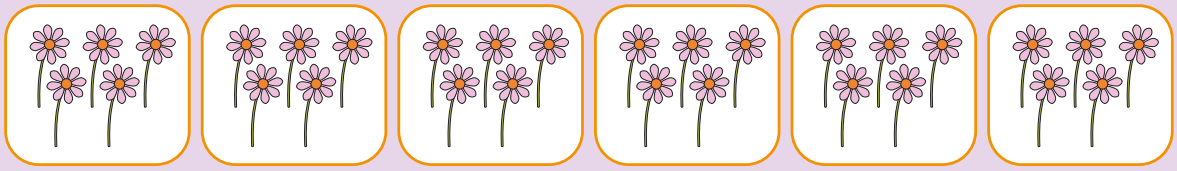

1 Complete the sentences.

There are ☐ equal groups of ☐ flowers.

There are ☐ flowers in total.

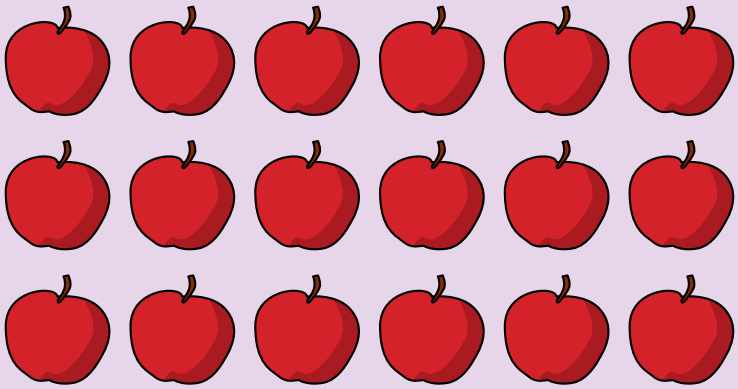

2 Complete the number sentences for the array of apples.

☐ + ☐ + ☐ = ☐

☐ × ☐ = ☐

© White Rose Maths 2020

**3**

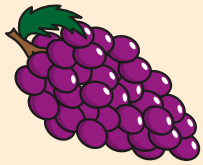

Four people have 8 grapes each.

How many grapes do they have altogether?

☐ grapes

**4** Complete the bar model.

| 40 | | | | |
|---|---|---|---|---|
| | | | | |

**5**

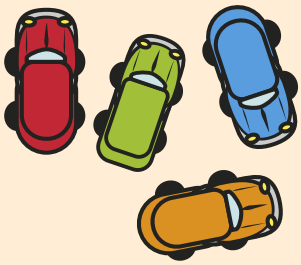

Teddy has 24 cars to tidy away.

8 cars fit in each box.

How many boxes does he need?

☐ boxes

© White Rose Maths 2020

6 Tick all the statements that are equal to 4 × 5

| | |
|---|---|
| 5 × 4 | |
| 4 × 4 + 4 | |
| 5 × 5 − 5 | |
| 4 × 4 + 5 | |

7 A blue hat costs £6

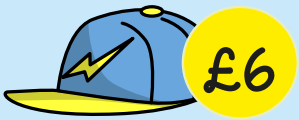


A red hat costs 4 times as much.

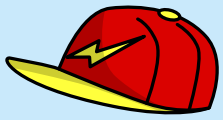

How much do the blue hat and the red hat cost **altogether**?

© White Rose Maths 2020

**8** Fill in the boxes.

Use a **different** number in each box.

$$30 \div \square = \square$$

$$\square = 30 \div \square$$

**9** Complete the number sentence.

$$\square \times 4 = 48 \div 4$$

**10** Amir is dividing a 2-digit number by 3

His answer is a whole number.

What could the missing digit be?

$$2\square \div 3$$

List all the possible answers.

© White Rose Maths 2020

# Answers

1. There are 6 equal groups of 5 flowers.
   There are 30 flowers in total.

2. 6 + 6 + 6 = 18
   3 × 6 = 18

3. 32 grapes

4.

| 40 | | | | |
|---|---|---|---|---|
| 8 | 8 | 8 | 8 | 8 |

5. 3 boxes

6.

| | |
|---|---|
| 5 × 4 | ✔ |
| 4 × 4 + 4 | ✔ |
| 5 × 5 − 5 | ✔ |
| 4 × 4 + 5 | |

7. 6 × 4 = 24 £24 + £6 = £30
   The blue hat and the red hat cost £30 altogether.

8. 30 ÷ 10 = 3
   5 = 30 ÷ 6

9. 3 × 4 = 48 ÷ 4

10. The missing digit could be 1, 4 or 7 (21, 24, 27)

© White Rose Maths 2020